Name:_____ Date:_____

2D Shapes Properties

Write the properties of these 2D shapes

2D shape	Number of sides	Number of corners
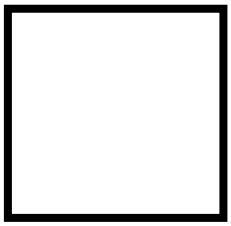		
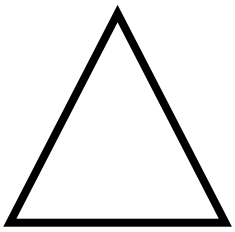		
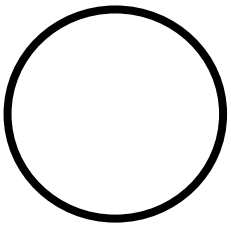		
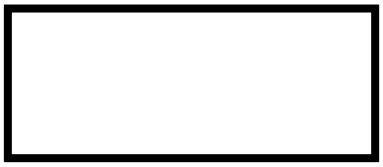		