Name:_____ Date:_____

Ladybird Doubling

Double the ladybirds' spots and complete the addition sums.

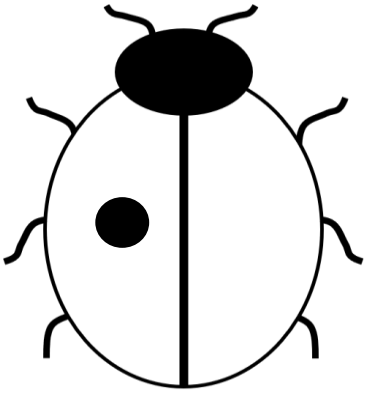

1 + 1 = ☐

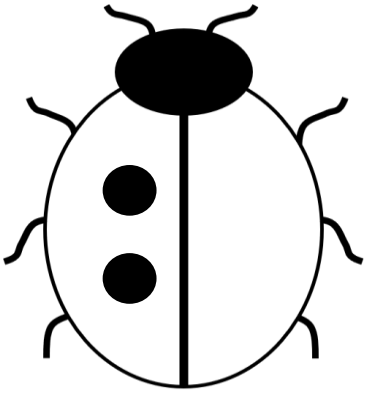

2 + 2 = ☐

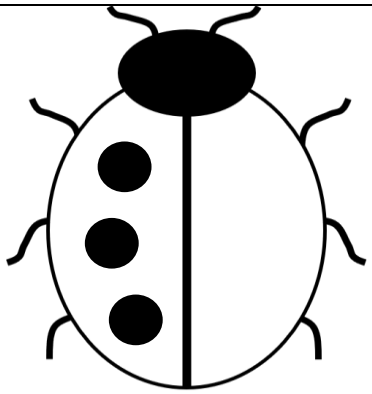

3 + 3 = ☐

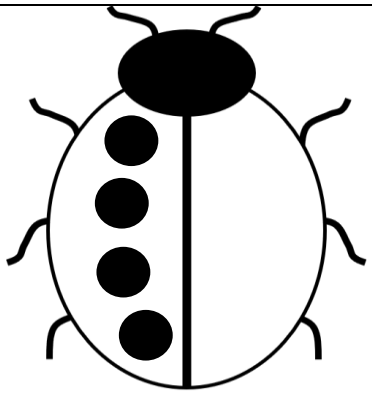

4 + 4 = ☐

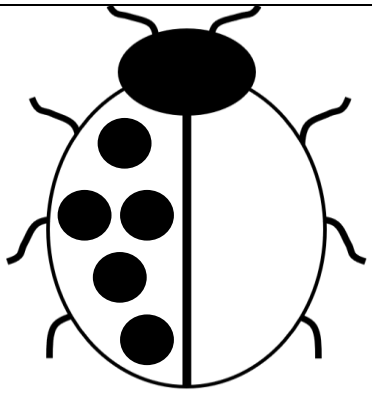

5 + 5 = ☐

Name:_____ Date:_____

Ladybird Doubling

Double the ladybirds' spots and complete the addition sums.

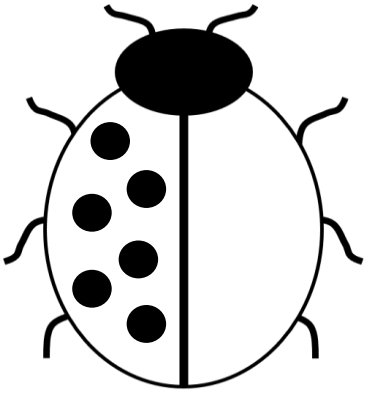

6 + 6 = ☐

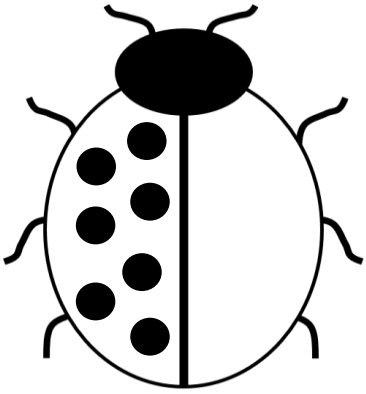

7 + 7 = ☐

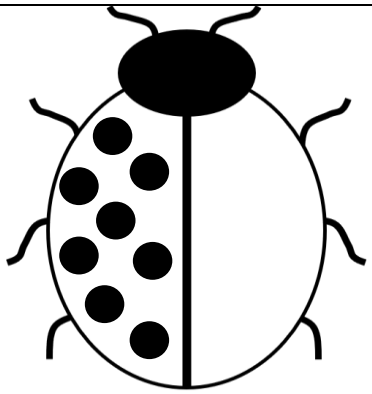

8 + 8 = ☐

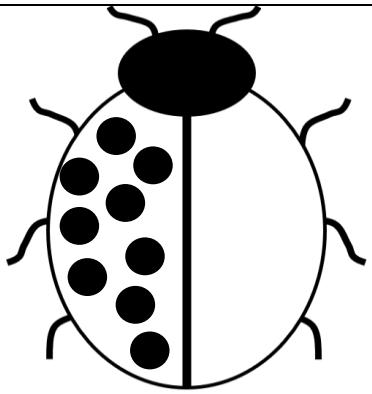

9 + 9 = ☐

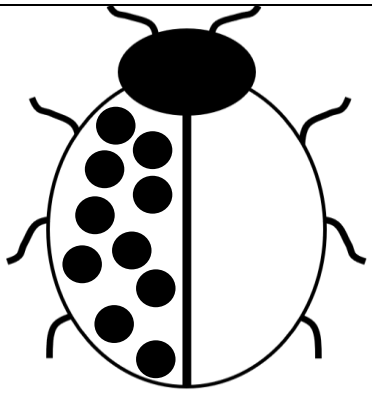

10 + 10 = ☐